Pets I Spy and Add to 10 **Answers**

Count the number of each type of pet picture needed in the addition number sentence. Write the numbers in the boxes to create and solve an addition number sentence.

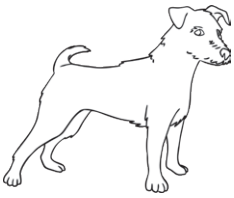

4 + 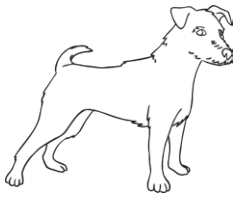 4 = 8

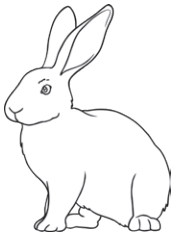

3 + 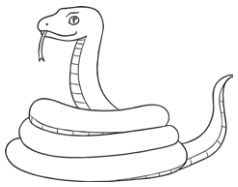 2 = 5

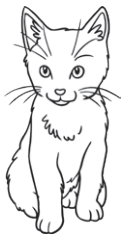

7 + 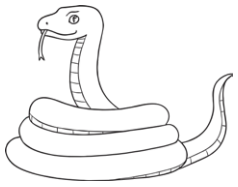 2 = 9

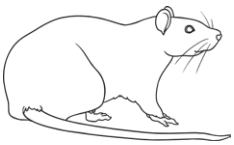

9 + 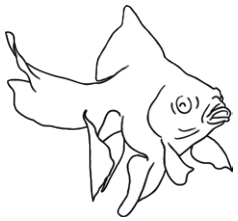 1 = 10

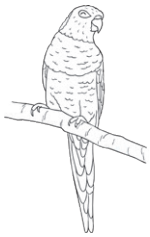

5 + 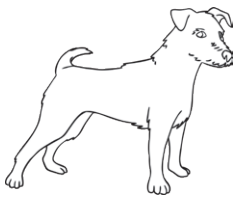 4 = 9